解　答　用

地学問題　Ⅰ

問 1

ア

イ

ウ

エ

問 2

問 3

教学社　本解答用紙は大学からの提供・許諾を得て掲載しています。本解答用紙の無断複製・転載を禁じます。

解　　答　　用

問 4

問 5

問 6

教学社　本解答用紙は大学からの提供・許諾を得て掲載しています。本解答用紙の無断複製・転載を禁じます。

解　　答　　用

地学問題　Ⅱ

問 1

ア

イ

ウ

問 2

問 3

教学社　本解答用紙は大学からの提供・許諾を得て掲載しています。本解答用紙の無断複製・転載を禁じます。

解　答　用

問 4

(1)

(2)

(3) P

Q

教学社　本解答用紙は大学からの提供・許諾を得て掲載しています。本解答用紙の無断複製・転載を禁じます。

解　　答　　用

地学問題　Ⅱ

問 5

問 6

(1)

(2)

教学社　本解答用紙は大学からの提供・許諾を得て掲載しています。本解答用紙の無断複製・転載を禁じます。

解　　答　　用

地学問題　Ⅲ

問 1

ア

イ

問 2

問 3

(1)

教学社　本解答用紙は大学からの提供・許諾を得て掲載しています。本解答用紙の無断複製・転載を禁じます。

解　　答　　用

(2)

教学社　本解答用紙は大学からの提供・許諾を得て掲載しています。本解答用紙の無断複製・転載を禁じます。

解　　答　　用

地学問題　Ⅲ

問 4

(1)

(2)

教学社　本解答用紙は大学からの提供・許諾を得て掲載しています。本解答用紙の無断複製・転載を禁じます。

解　　答　　用

問 5

教学社　本解答用紙は大学からの提供・許諾を得て掲載しています。本解答用紙の無断複製・転載を禁じます。

解　答　用

地学問題　Ⅳ

問 1

ア

イ

ウ

エ

オ

問 2

教学社　本解答用紙は大学からの提供・許諾を得て掲載しています。本解答用紙の無断複製・転載を禁じます。

解　答　用

問 3

問 4

(1)

a

b

c

(2)

教学社　本解答用紙は大学からの提供・許諾を得て掲載しています。本解答用紙の無断複製・転載を禁じます。

地学問題　Ⅳ

(3)

(4)

教学社　本解答用紙は大学からの提供・許諾を得て掲載しています。本解答用紙の無断複製・転載を禁じます。